Counting Coins Revision

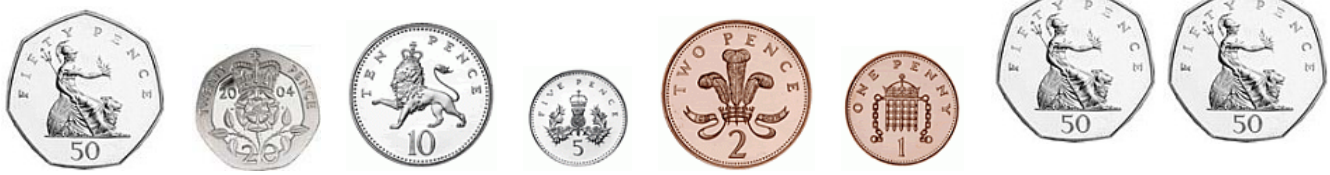

50p 20p 10p 5p 2p 1p 100p = £1

Count up →

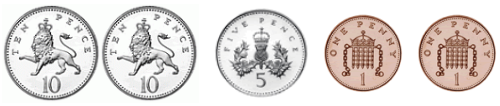

20p 25p 26p 27p

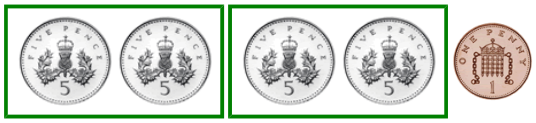

10p 20p 21p

Count each two fives as a ten.

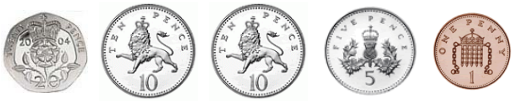

20p 30p 40p 45p 46p

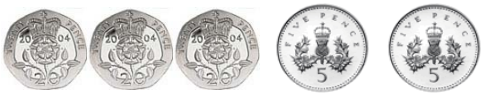

60p 65p 70p

1. How much money is there? Write down the amount in pence.

a.

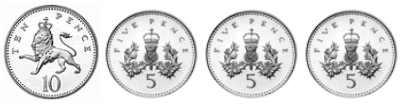

b.

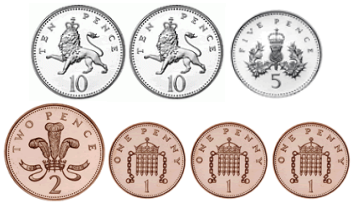

c.

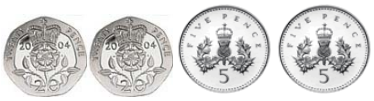

d.

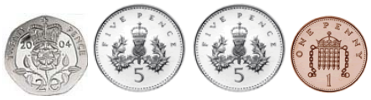

e.

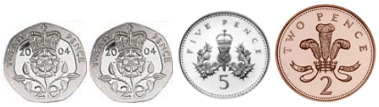

f.

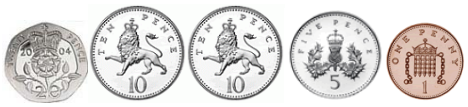

g.

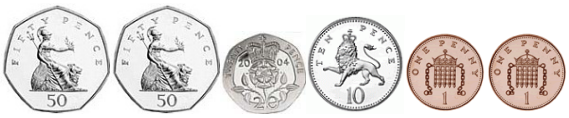

h.

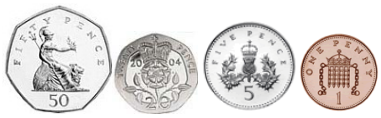

Sample worksheet from
www.mathmammoth.com