Construct Line Segments and Angles

In the following problems, use only a compass and straightedge.

1. Construct a line segment congruent to this one.

2.

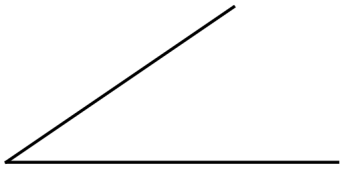

Construct an angle congruent to this one.

3.

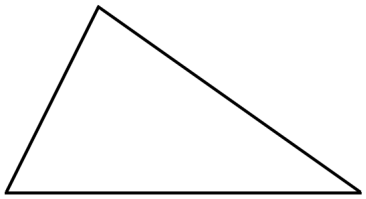

Construct a copy of this triangle.

4.

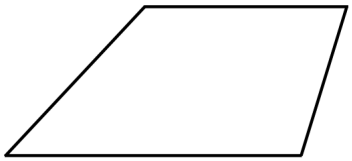

Construct a copy of this quadrilateral.

5.

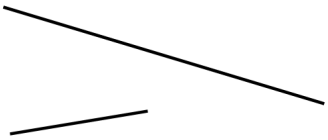

Construct a line segment with a measure that is the sum of the measures of these two line segments:

6. Construct a line segment with a measure that is the difference of the measures of the two line segments above.

7.

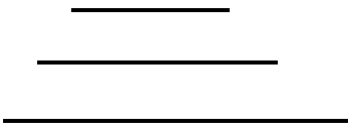

Construct a triangle using these line segments as its sides:

Sample worksheet from
www.mathmammoth.com