Counting One, Two, and Five-Cent Coins

This coin is worth 1 cent (euro cent). We write 1 c.	This coin is worth two cents. We write 2 c.	This coin is worth five cents = 5 c.

In the exercises we use small pictures of these coins.
Can you tell which is which?

Do not confuse these coins! They are all copper-coloured. The five-cent coin is the largest of these three, and the two-cent coin is larger than the one-cent coin. To be sure, look at the number written on them.

Count up → 5 10 12 13 14 15

To find the total cent-value, add the cent-values. It's called **counting up**.

Start counting with the coins of the largest value. The total on the right is 15 cents.

1.

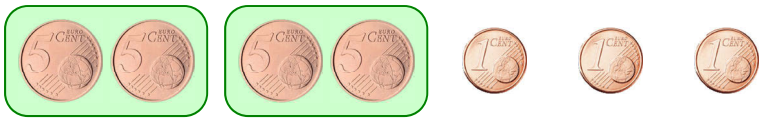

Count and write the total amount in cents.

a. _____c	**b.** _____c	**c.** _____c
d. _____c	**e.** _____c	**f.** _____c
g. _____c	**h.** _____c	**i.** _____c

10 c 20 c 21 c 22 c 23 c

You can count each set of two fives as a ten.

2. Count and write the total amount in cents; especially notice all of the fives.

a. 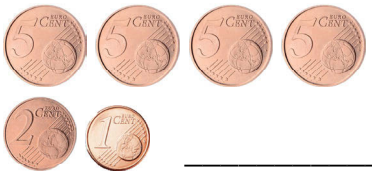 _____c	**b.** 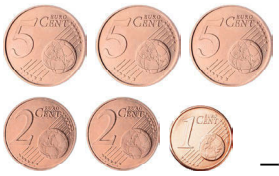 _____c
c. 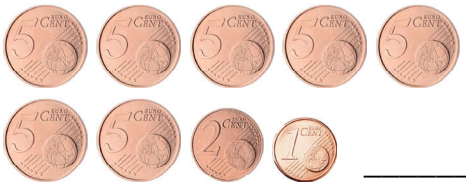 _____c	**d.** 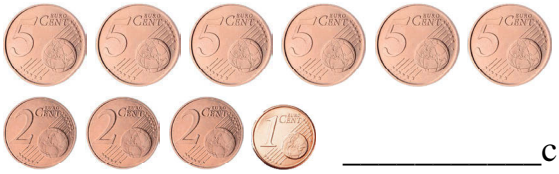 _____c

Many ways to make the same amount!

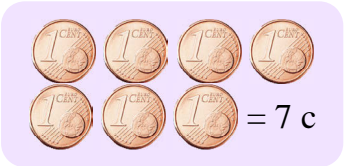

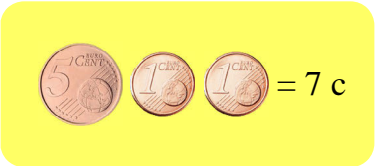

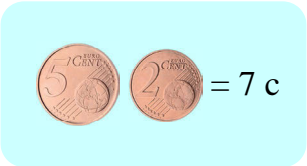

Each collection below shows 7 cents, but uses different coins.

If the cent-amount ends in 5, 6, 7, 8, or 9, it is good to use the five-cent coin.

3. Make these amounts of money in different ways. Use five-cent, two-cent and one-cent coins. You can use real money or draw red circles with “5”, with “2”, and with “1”.

a. 8 cents	**b.** 6 cents	**c.** 11 cents