Adding on a Number Line

5 + 3 = 8

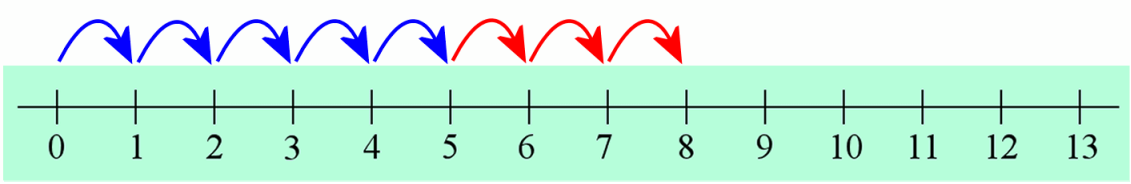

First jump 5... **Then jump 3 more.** **You land on 8.**

1. Draw the jumps to illustrate the addition and find the answer.
   You can use a different color for each number when you draw the jumps.

a.

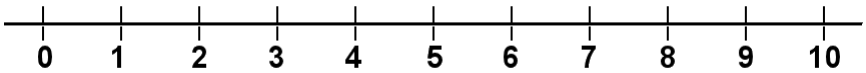

5 + 2 = _____

b.

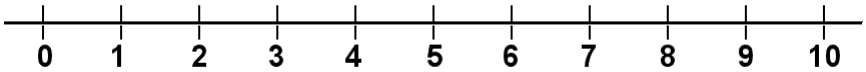

4 + 1 = _____

c.

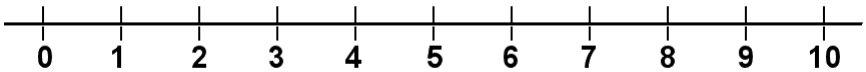

6 + 3 = _____

d.

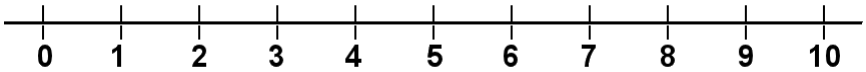

9 + 1 = _____

e.

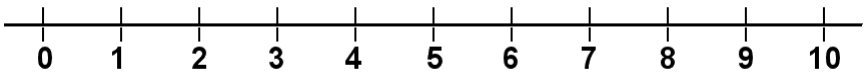

7 + 3 = _____

f.

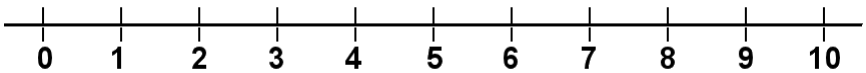

4 + 3 = _____

Sample worksheet from
www.mathmammoth.com